GREENLAWNS HIGH SCHOOL

TERMINAL EXAMINATION YEAR-2020

Subject: HISTORY-CIVICS Class: VI

Time: 2 HOURS Marks: 60

Instructions: The answers to all the questions to be written on composition sheets.

All questions are compulsory. After the completion of the paper, the clear pictures of the composition sheets should be uploaded as a PDF file. Make sure the file is named as the students' name and Roll no.

Section A -Objectives

HISTORY

I. Fill in the blanks. [8]

1. The Egyptian deserts served as _____ to foreign invasions.
2. Indus Valley Civilization belonged to the _____.
3. Aryans first settled in the _____ region, that is the region of seven rivers.
4. _____ are lengthy poems that describe the brave deeds and adventures of warriors.
5. Men and women in ancient Egypt wore dresses made of white _____.
6. _____ means 'mound of the dead.'
7. The _____ tree was probably regarded as sacred by the Harappans.
8. _____ is a Sanskrit word meaning knowledge and wisdom.

II. State whether the following statements are true or false, if false correct the underlined word/words. [6]

1. The ancient Egyptians believed that a dead person lived on in his tomb, which was his eternal home.
2. Harappa is situated on the banks of the river Ravi.
3. The yagnas were performed by the Kshatriyas.
4. The Aryans developed a form of writing called hieroglyphic script.
5. The main occupation of the people of the Indus Valley Civilization was trading.
6. The Aryans were fond of indoor activities.
7. After completing their education, the students in the gurukul paid guru dakshina to their teachers.
8. The Great Granary was probably used during religious ceremonies.

III. Match column A with column B and write the answers. [6]

A	B
1. Vayu	a. goddess of dawn
2. Surya	b. god of rain
3. Indra	c. god of plants
4. Agni	d. sun god
5. Usha	e. god of wind
6. Soma	f. god of fire

IV. Observe the given picture carefully and answer the following questions. [10]

A.

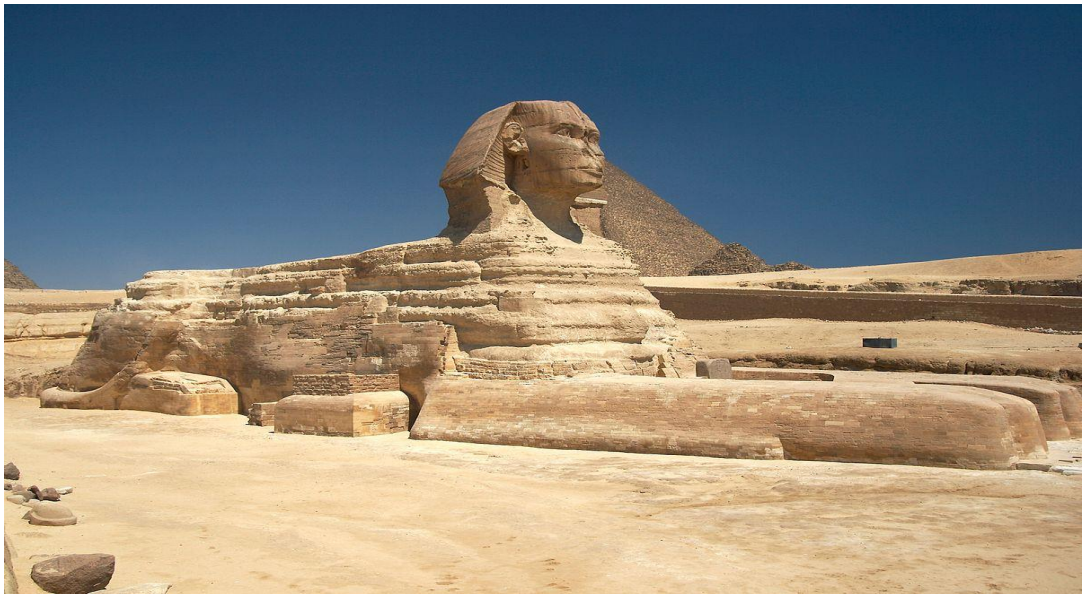

1. Identify the given picture [1]
2. Where is it situated? [1]
3. Describe the given figure. [1]
4. Out of what is the figure carved out? [2]

B.

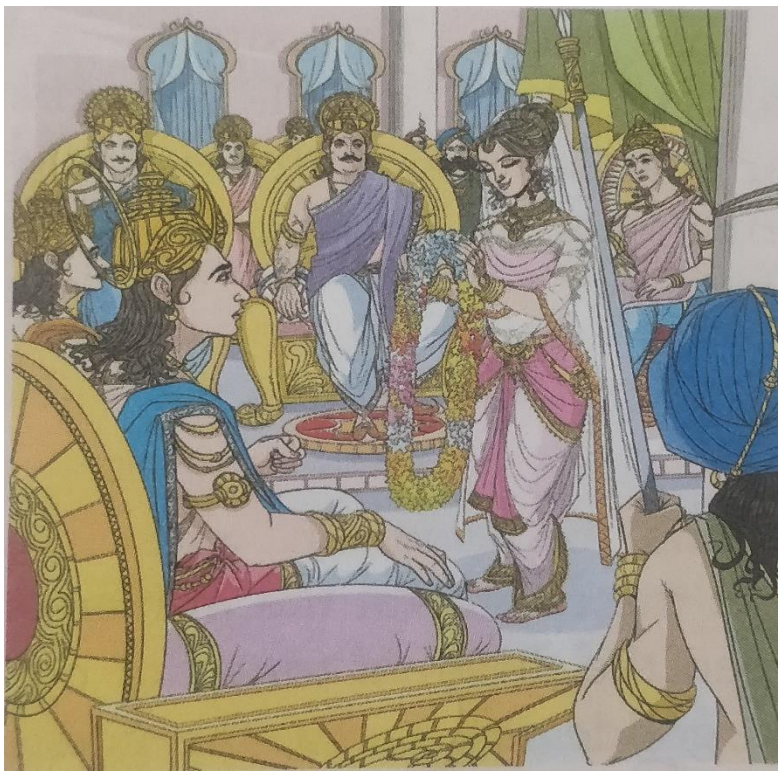

1. Identify the ceremony in the given picture. [1]
2. Explain the ceremony in brief. [2]
3. What was the position of women during this period? [2]

V.

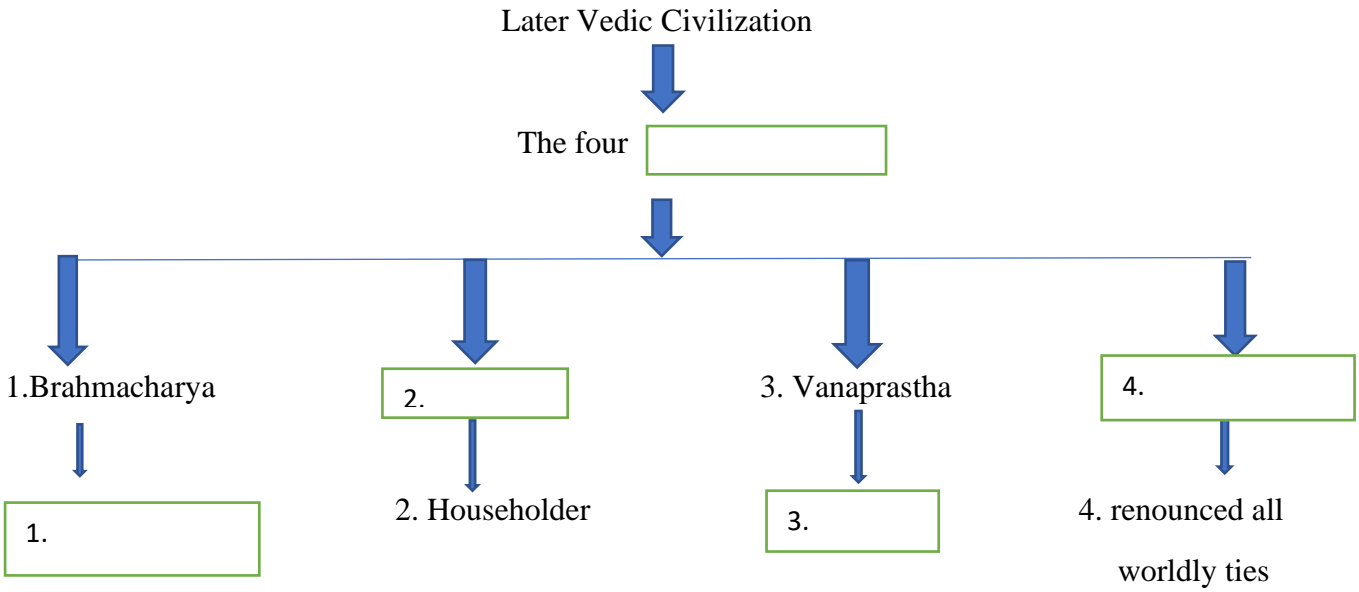

Complete the following chart: [5]

SECTION B - OBJECTIVES
CIVICS

I. Name the following. [5]

1. It consists of elected senior members of the village.
2. It consists of all the adult members of the village.
3. The head of the village or head of the gram panchayat,
4. It is also known as the district board.
5. It consists of the elected members who settle dispute among people.

SECTION C- SUBJECTIVES

II. Answer the following in one sentence. [4]

1. Who was Cleopatra?
2. Name any two sites of Indus Valley Civilization.
3. What is Early Vedic period also known as?
4. Name any two important religious books of the Aryans?

III. Explain the following terms. [6]

1. Aryavarta.
2. Assembly Hall
3. Mummification.

IV. Answer the following questions in brief. [10]

1. Why is Egypt called the 'Gift of river Nile?' (give any 2 reasons)
2. Who were Indo Aryans?
3. Who wrote Ramayana and Mahabharata?
4. Mention any 2 compulsory functions of the panchayat.
5. State any two functions of gram panchayat.

ALL THE BEST